How many sides does each shape have?

Match the shape to the number.

5

3

4

1

6

Shape match

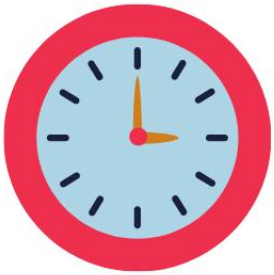

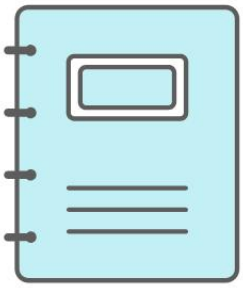

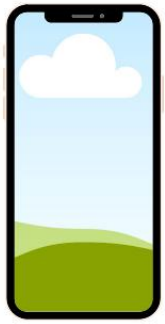

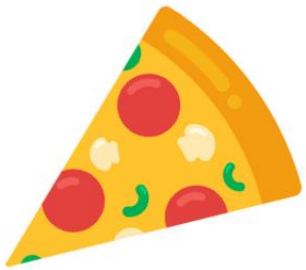

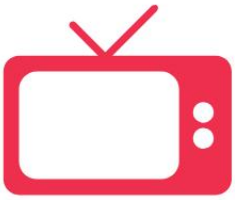

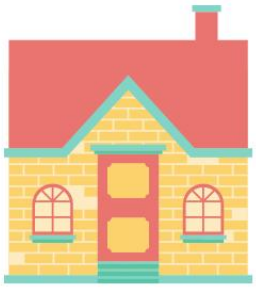

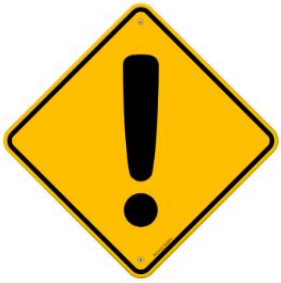

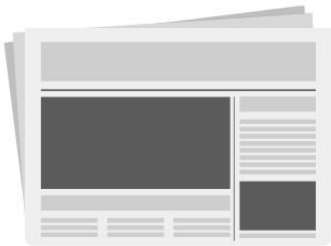

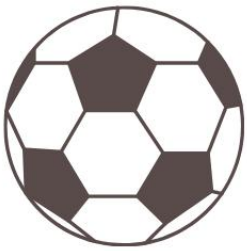

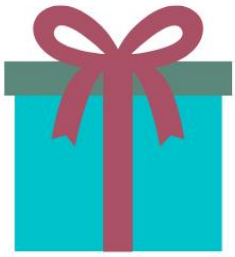

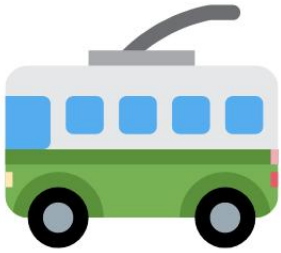

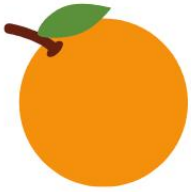

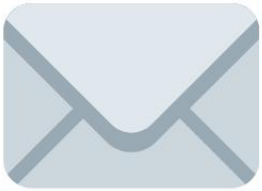

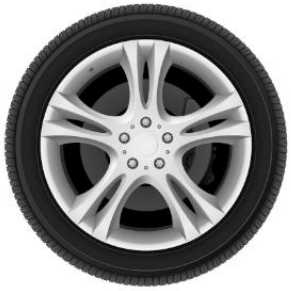

Cut out the objects and stick them onto their matching shape:

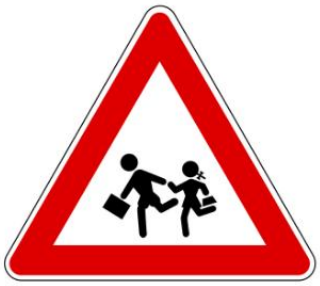
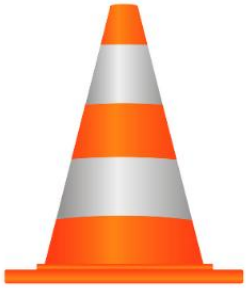

Complete the patterns

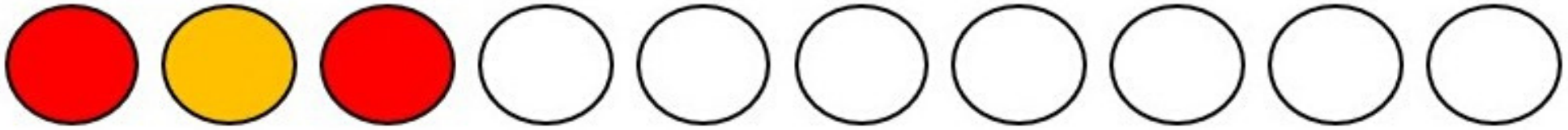

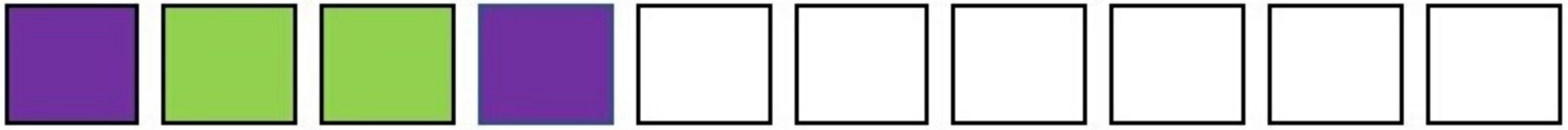

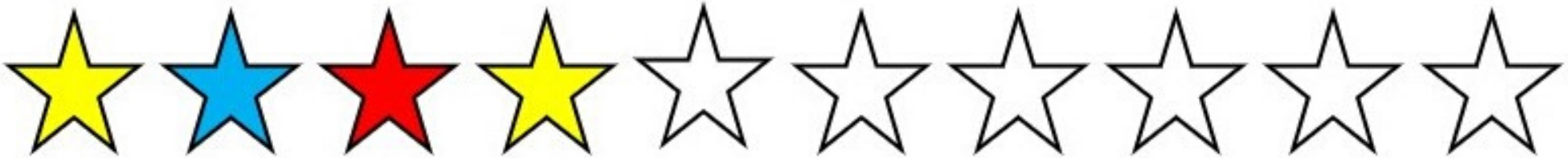

Now create your own

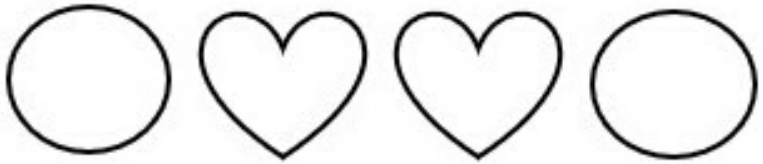

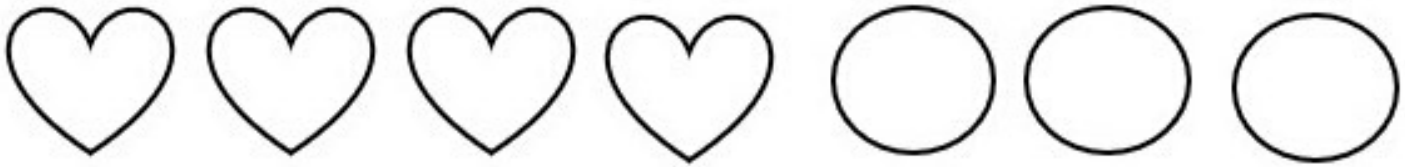

www.masandpas.com

Use the colour code to colour the train.

How many of each shape can you count?

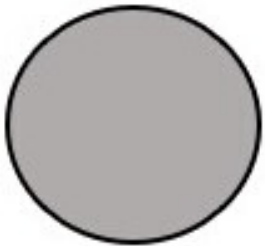

Circle: grey

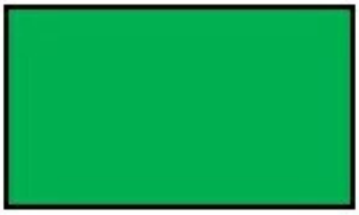

Rectangle: green

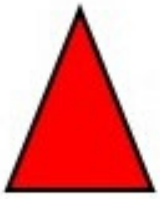

Triangle: red

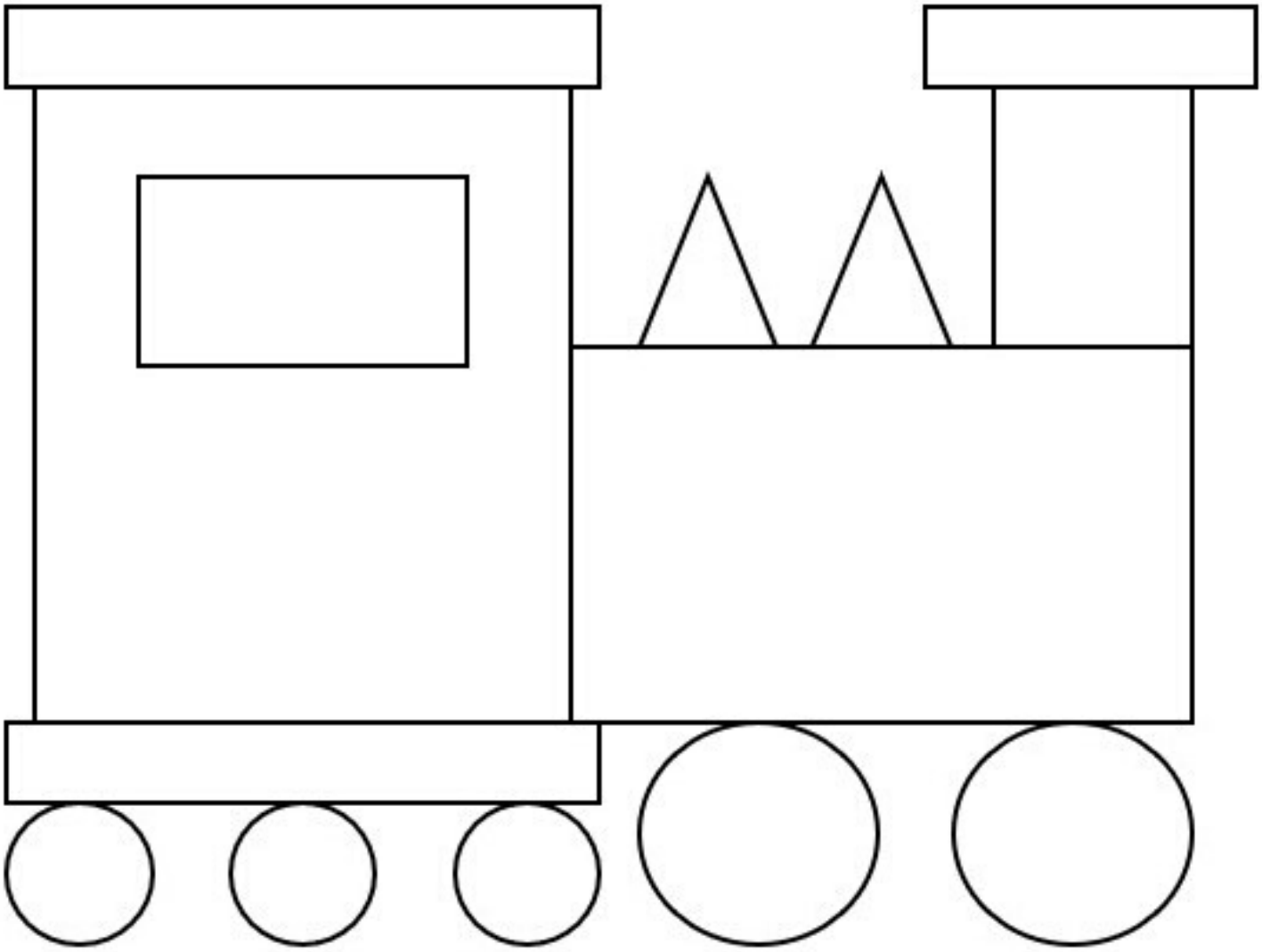

Shape Symmetry

Draw the other half of these shapes

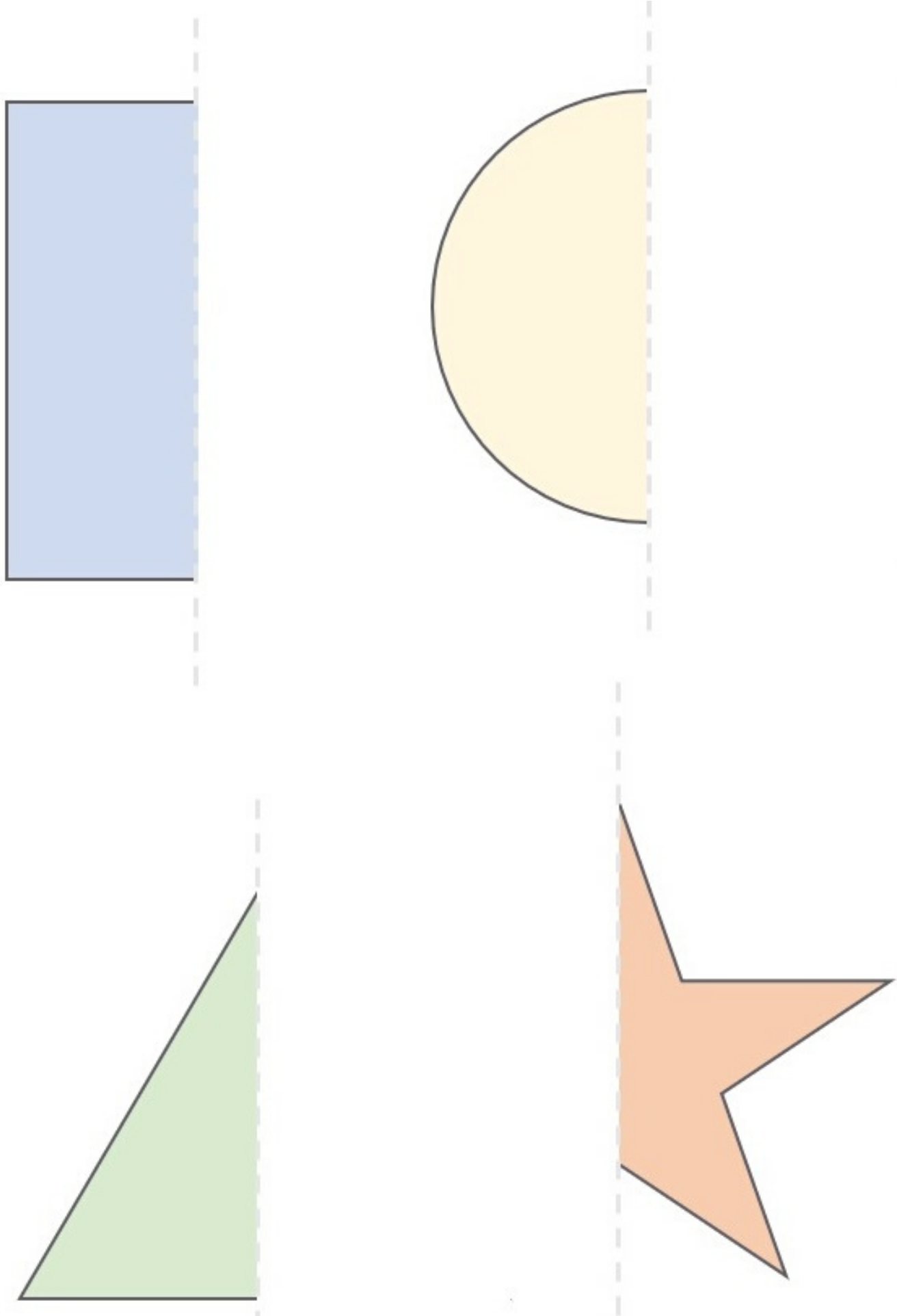

Trace, name and colour these shapes: